Math 116 — Practice for Exam 1

Generated January 25, 2021

Name: _____

Instructor: _____ Section Number: _____

---

1. This exam has 5 questions. Note that the problems are not of equal difficulty, so you may want to skip over and return to a problem on which you are stuck.
2. Do not separate the pages of the exam. If any pages do become separated, write your name on them and point them out to your instructor when you hand in the exam.
3. Please read the instructions for each individual exercise carefully. One of the skills being tested on this exam is your ability to interpret questions, so instructors will not answer questions about exam problems during the exam.
4. Show an appropriate amount of work (including appropriate explanation) for each exercise so that the graders can see not only the answer but also how you obtained it. Include units in your answers where appropriate.
5. You may use any calculator except a TI-92 (or other calculator with a full alphanumeric keypad). However, you must show work for any calculation which we have learned how to do in this course. You are also allowed two sides of a $3'' \times 5''$ note card.
6. If you use graphs or tables to obtain an answer, be certain to include an explanation and sketch of the graph, and to write out the entries of the table that you use.
7. You must use the methods learned in this course to solve all problems.

Semester	Exam	Problem	Name	Points	Score
Winter 2019	1	5		9	
Winter 2017	1	5	counting money	12	
Fall 2017	1	5	solar panel	10	
Winter 2018	1	2	owl and dove	9	
Fall 2015	1	2		7	
Total				47	

Recommended time (based on points): 42 minutes

5. [9 points] Before calculators existed, it was a difficult task for scientists and engineers to compute values of special functions like logarithm. In this problem, we will use simple arithmetic operations to approximate the value of $\ln 2$.
Note that for $x > 0$,

$$\ln x = \int_1^x \frac{1}{t}\, dt.$$

a. [3 points] Approximate the integral $\displaystyle\int_1^2 \frac{1}{t}\, dt$ using LEFT(4). Write out each term in your sum.

Answer: _____

b. [3 points] Which of the following are equal to the LEFT(n) approximations for $\displaystyle\int_1^2 \frac{1}{t}\, dt$? Circle the <u>one</u> best answer.

i. $\displaystyle\frac{1}{n}\sum_{i=0}^{n-1} \frac{1}{i}$

ii. $\displaystyle\frac{1}{n}\sum_{i=0}^{n} \frac{1}{1+i/n}$

iii. $\displaystyle\frac{1}{n}\sum_{i=0}^{n-1} \frac{1}{1+i/n}$

iv. $\displaystyle\frac{1}{n}\sum_{i=1}^{n} \frac{1}{i}$

v. $\displaystyle\frac{1}{n}\sum_{i=n}^{n} \frac{1}{1+i/n}$

vi. $\displaystyle\frac{1}{n}\sum_{i=0}^{n} \frac{1}{1+1/n}$

c. [3 points] How many subintervals would be needed so that a scientist who lived before calculators were invented would be certain that the resulting left-hand Riemann sum approximates $\ln(2)$ to within 0.01? Justify your answer.

Answer: _____

5. [12 points] Several high-ranking Illuminati officials are relaxing while counting their money. There is so much money to count that the process takes many hours. The rate (in millions of dollars per hour) at which they count the money is given by the function $M(t)$, where t is the number of hours since they began counting. Several values of this function are given in the table below.

t (hours)	0	2	4	6	10	14
$M(t)$ (million \$/hour)	5	6	11	12	10	3

Note: The function $M(t)$ is continuous. Between each of the values of t given in the table, the function $M(t)$ is always increasing or always decreasing.

a. [2 points] Write, but do **not** evaluate, a definite integral that gives the total amount of money, in millions of dollars, the officials counted from the time they started until the time when they were counting the money the fastest.

b. [3 points] Write out the terms of a left Riemann sum with 3 equal subdivisions to estimate the integral from (a). Does this sum give an overestimate or an underestimate of the integral?

c. [4 points] Based on the data provided, write a sum that gives the best possible **overestimate** for the total amount of money, in millions of dollars, counted during the first 14 hours of counting.

d. [3 points] What is the difference, in millions of dollars, between the best possible overestimate and the best possible underestimate for the total amount of money counted during the first 14 hours of counting?

5

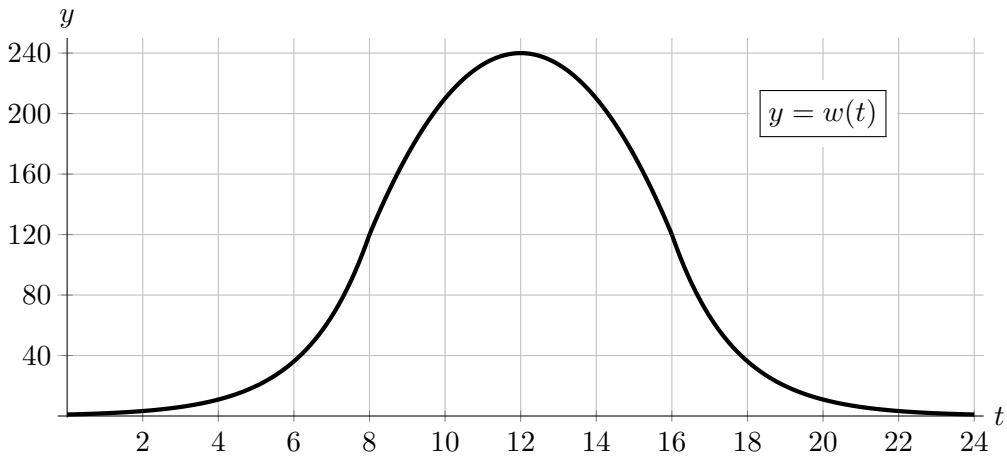

. [10 points] Suppose that the function $w(t)$ shown in the graph below models the power, in kilowatts, that is harvested at a particular solar panel installation in northern Norway at time t, where t is measured in hours after midnight on a typical summer day.

Consider the function W defined by

$$W(x) = \int_{2x}^{2x+4} w(t)\,dt.$$

Be sure to show your work very carefully on all parts of this problem.

a. [3 points] Estimate $W(4)$. In the context of this problem, what are the units on $W(4)$?

Answer: $W(4) \approx$ _____ **Units:** _____

b. [4 points] Estimate $W'(4)$. In the context of this problem, what are the units on $W'(4)$?

Answer: $W'(4) \approx$ _____ **Units:** _____

c. [3 points] Estimate the value(s) of x at which $W(x)$ attains its maximum value on the interval $0 \le x \le 8$. If there are no such values, explain why.

2

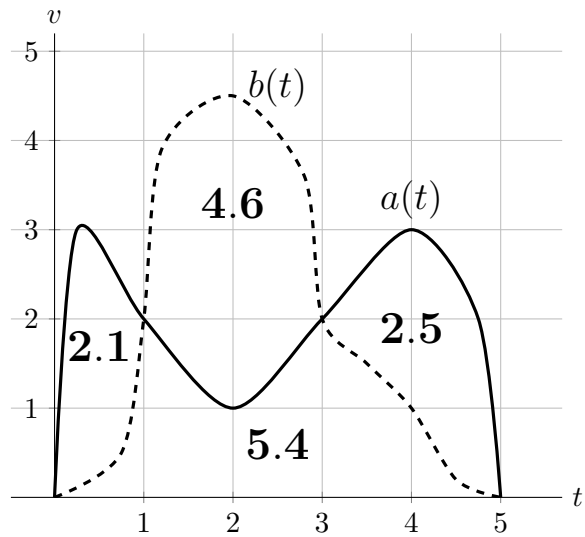

. [9 points]

When Alejandra and Brontel were children they spent summer mornings chasing birds in flight. One memorable day they encountered an owl. The following graph shows the velocities $a(t)$ of Alejandra (solid) and $b(t)$ of Brontel (dashed), measured in meters per second, t seconds after the owl took off. The area of each region is given.

a. [1 point] How far (in meters) do Alejandra and Brontel chase the owl?

Answer: _____

b. [5 points] Suppose the owl ascends to a height of h meters according to $h(t) = \sqrt{t}$ where t is seconds since it went airborne. Let $L(h)$ be the number of meters Alejandra is ahead of Brontel when the owl is h meters above ground. Write an expression for $L(h)$ involving integrals and compute $L'(2)$.

Answer: $L(h) =$ _____

$L'(2) =$ _____

c. [3 points] The next bird to pass is a dove. This time Alejandra runs twice as fast and Brontel runs three times as fast as they did when chasing the owl. How much faster (in m/s) is Brontel than Alejandra on average in the first 5 seconds?

Answer: _____

2. [7 points] Suppose

$$G(x) = \int_{2x^3}^{1/4} \cos^2(t^2)dt.$$

a. [3 points] Calculate $G'(x)$.

b. [4 points] Find a constant a and a function h so that

$$G(x) = \int_a^x h(t)dt.$$

$a =$ _____

$h(t) =$ _____