# PubPol/Econ 541

Class 13

# **Multi-Market Analysis**

by
Alan V. Deardorff
University of Michigan
2022

# Announcement

- Quiz:

| Q3 | Q4 | Q5 | Q6 |
|---|---|---|---|
| 6.78 | 8.03 | 8.62 | 7.20 |
| 6.5 | 8 | 9 | 8 |
| 9.5 | 10 | 10 | 9.5 |
| 4 | 5.5 | 6 | 3 |
| 1.97 | 1.24 | 1.21 | 1.86 |

- No quiz this week

# Announcement

- Next class: Visit by Ira Shapiro
  - General Counsel in the Office of the U.S. Trade Representative during the Clinton administration
  - Slides posted and required
  - Come prepared with questions to ask Mr Shapiro

# Pause for News

# Outline

- Large country tariff
- Differentiated-Product Import, Small Country
- Imported Input to Production of Final Good
- Tariff on Import from One Country but Not Another

# Recall: Small-Country Tariff

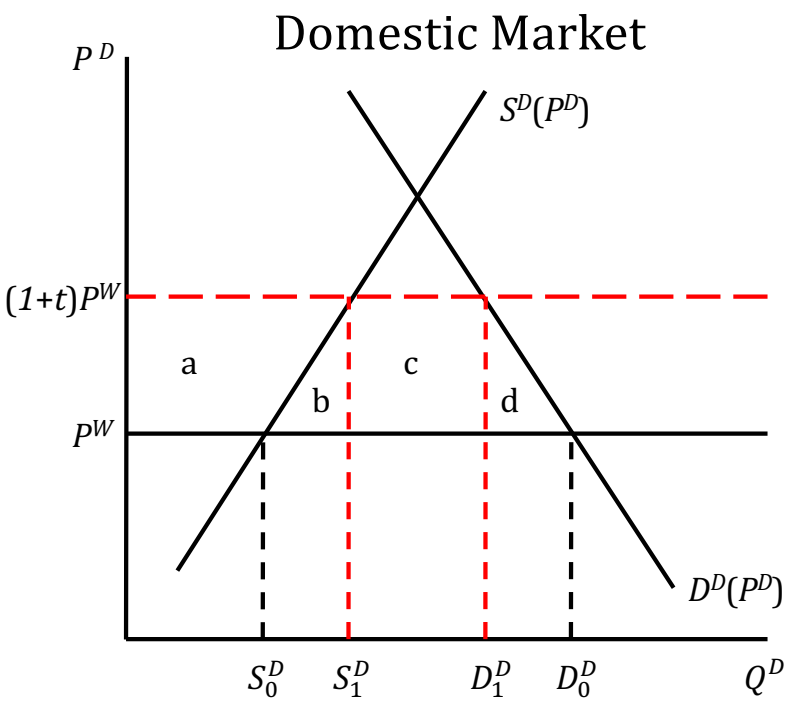


| Welfare Effects of Tariff: | |
|---|---|
| Dom sup's | +a |
| Dom dem's | −(a+b+c+d) |
| Dom gov't | +c |
| Dom cty | −(b+d) |

Figure 1
Tariff in a Small Country on a Homogeneous Good

# Outline

- Large country tariff
- Differentiated-Product Import, Small Country
- Import Input to Production of Final Good
- Tariff on Imports from One Country but Not Another

# Recall: Large-Country Tariff

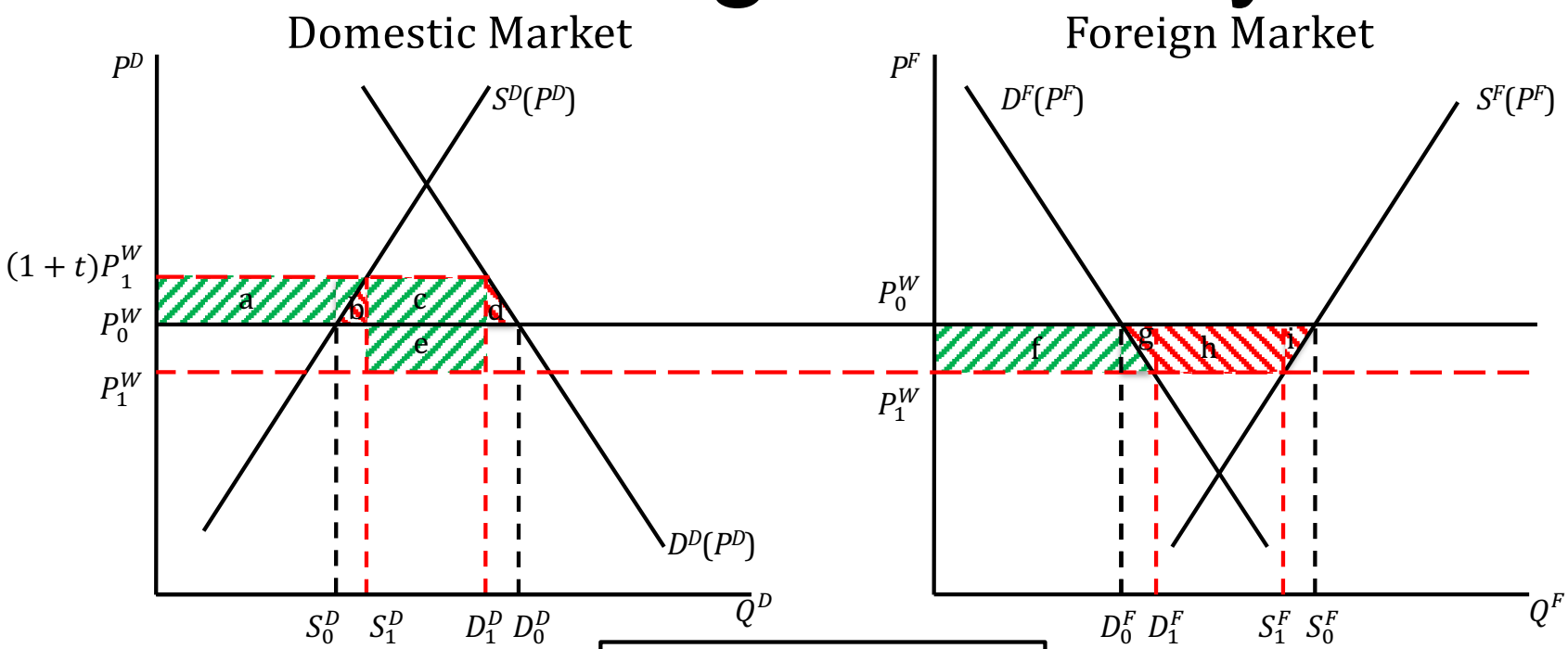


| Welfare Effects of Tariff: | |
|---|---|
| Dom sup's | +a |
| Dom dem's | −(a+b+c+d) |
| Dom gov't | +(c+e) |
| Dom cty | +e−(b+d) |
| | |
| For sup's | −(f+g+h+i) |
| For dem's | +f |
| For gov't | 0 |
| For cty | −(g+h+i) |
| | |
| World | −(b+d+g+i) |

This <u>was</u> a multi-market analysis

Figure 2

Tariff in a Large Country ("Domestic") on a Homogeneous Good

# Pause for Discussion

# Questions

- In the case of a large-country tariff, what would a graph of the welfare of the tariff-levying country look like as a function of the size of the tariff?

# From Class 4, Sept 13:

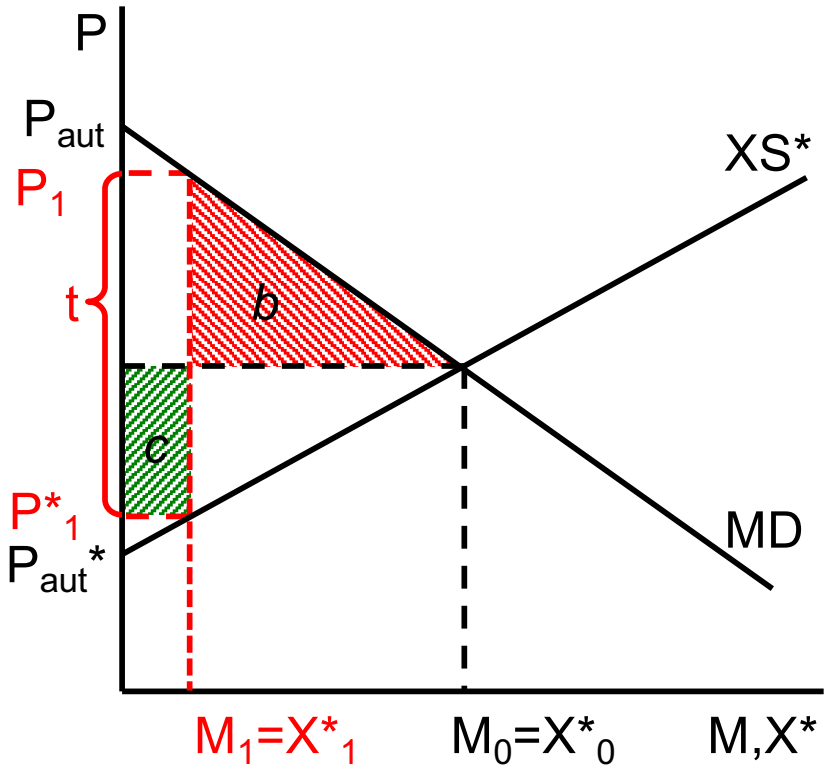


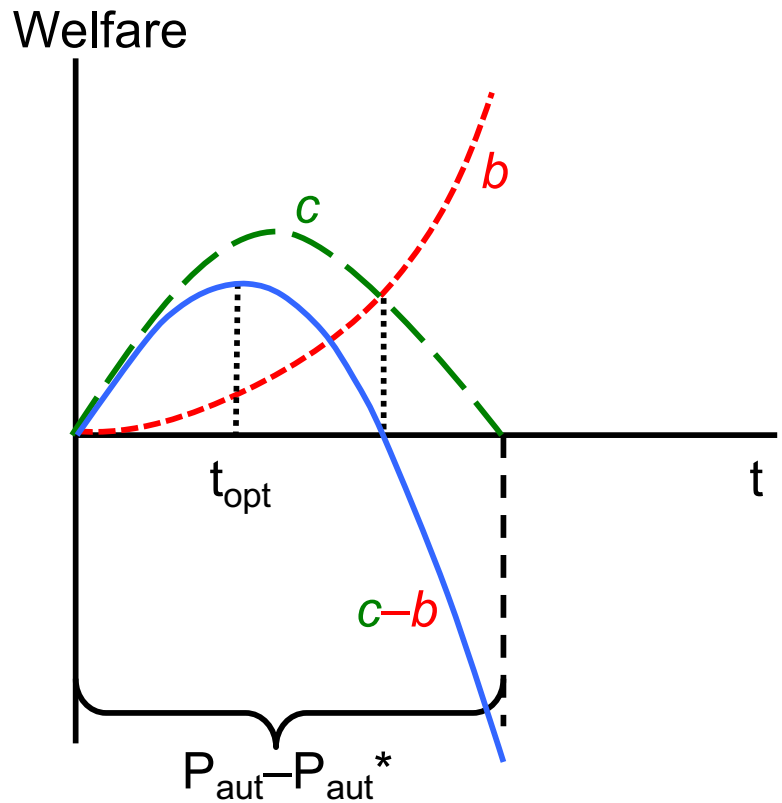

# Questions

- In the case of a large-country tariff, what would a graph of the welfare of the tariff-levying country look like as a function of the size of the tariff?
- With an unchanged tariff, what will happen to prices in the two countries if there is a right-ward shift of
  - Home supply
  - Home demand
  - Foreign supply
  - Foreign demand

# Outline

- Large country tariff
- Differentiated-Product Import, Small Country
- Import Input to Production of Final Good
- Tariff on Imports from One Country but Not Another

# Differentiated-Product Import, Small Country

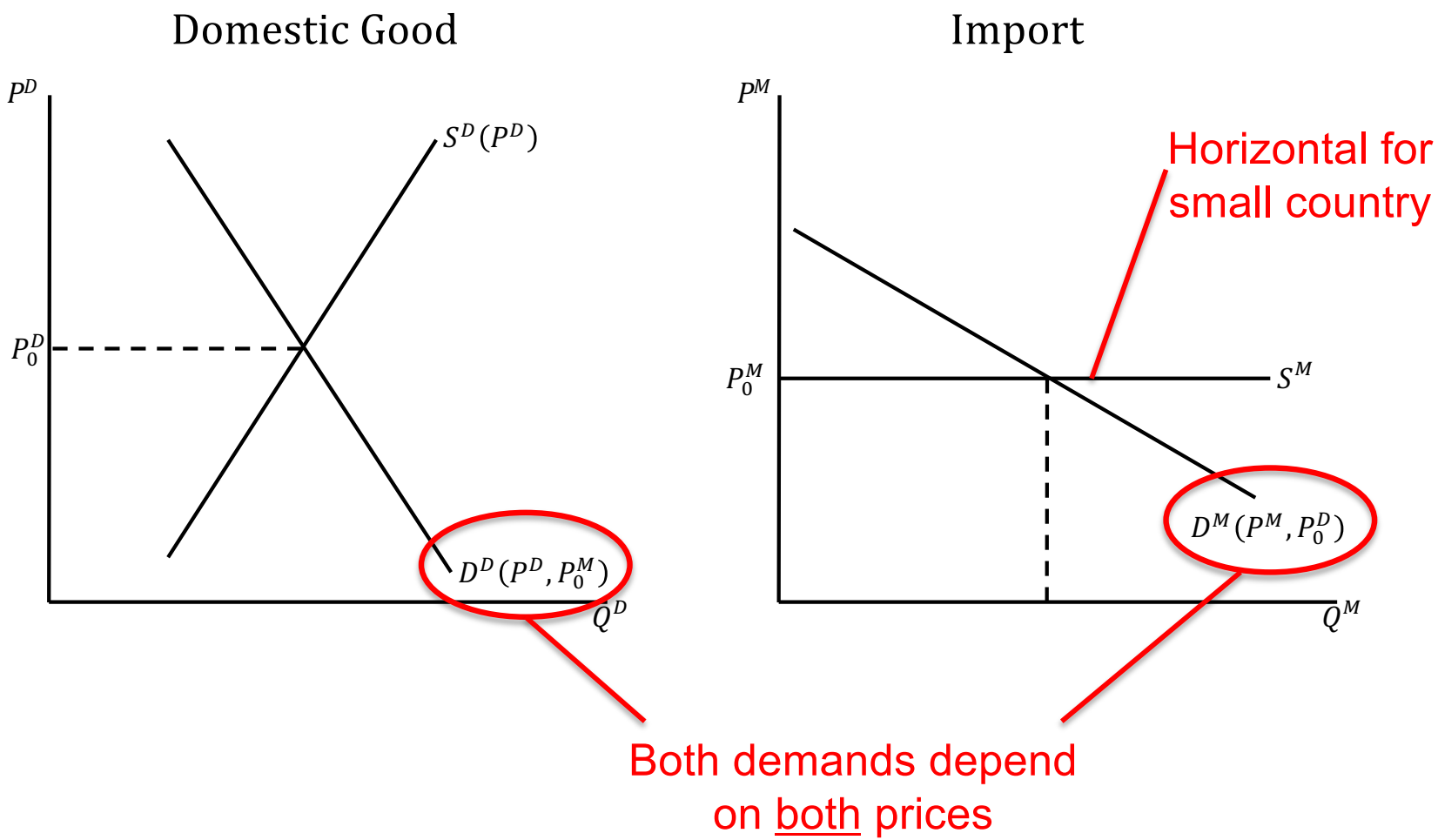


Figure 4
Tariff on Imported Imperfect Substitute for Domestic Good

# Differentiated-Product Import, Small Country

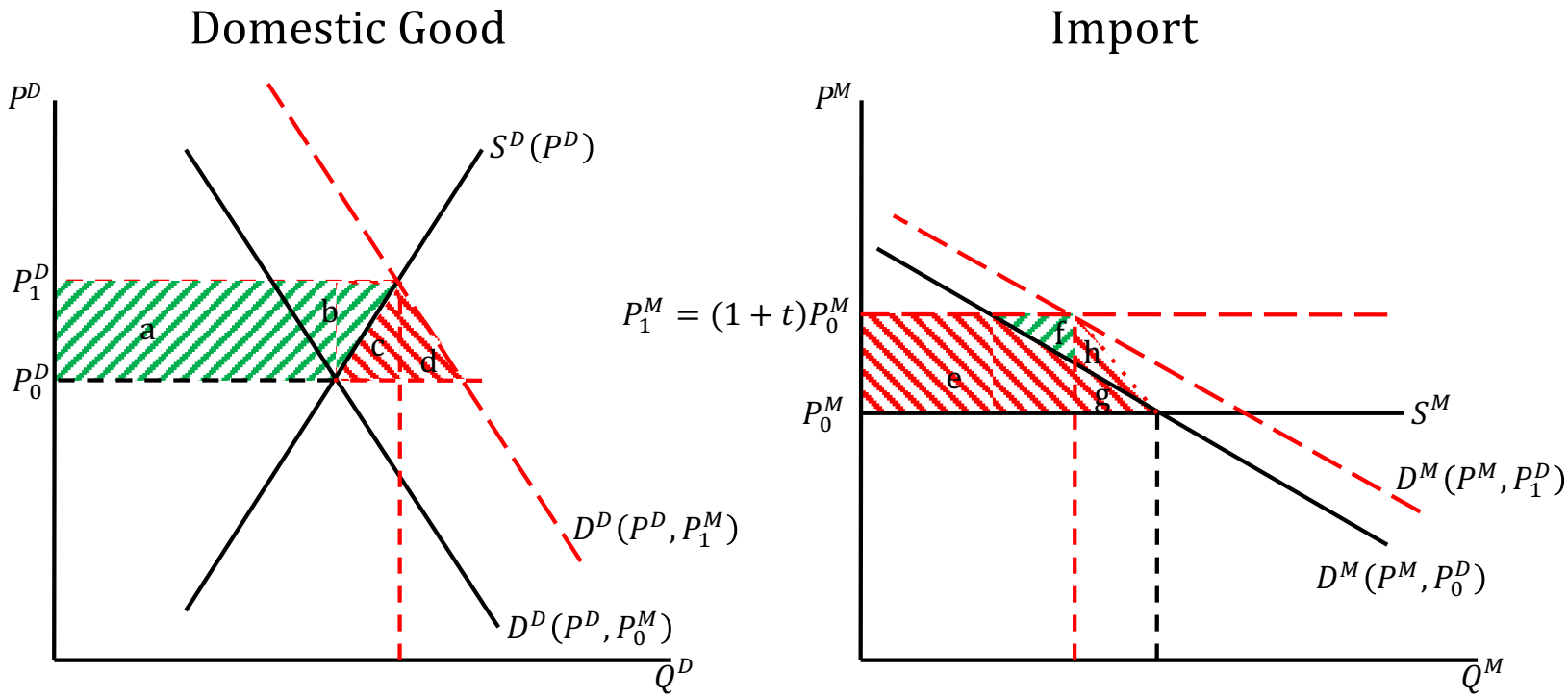


| Welfare Effects of Tariff: | |
|---|---|
| Dom sup's | +(a+b) |
| Dom dem's | −(a+b+c+d) |
| & | −(e+g) |
| Dom gov't | +(e+f) |
| Dom cty | −(c+d+g−f) |

But (c+d) = (f+h)
(Why? Trust me.)

So
Dom cty −(f+h+g−f)
= − (h+g)

Figure 4
Tariff on Imported Imperfect Substitute for Domestic Good

# Differentiated-Product Import, Small Country

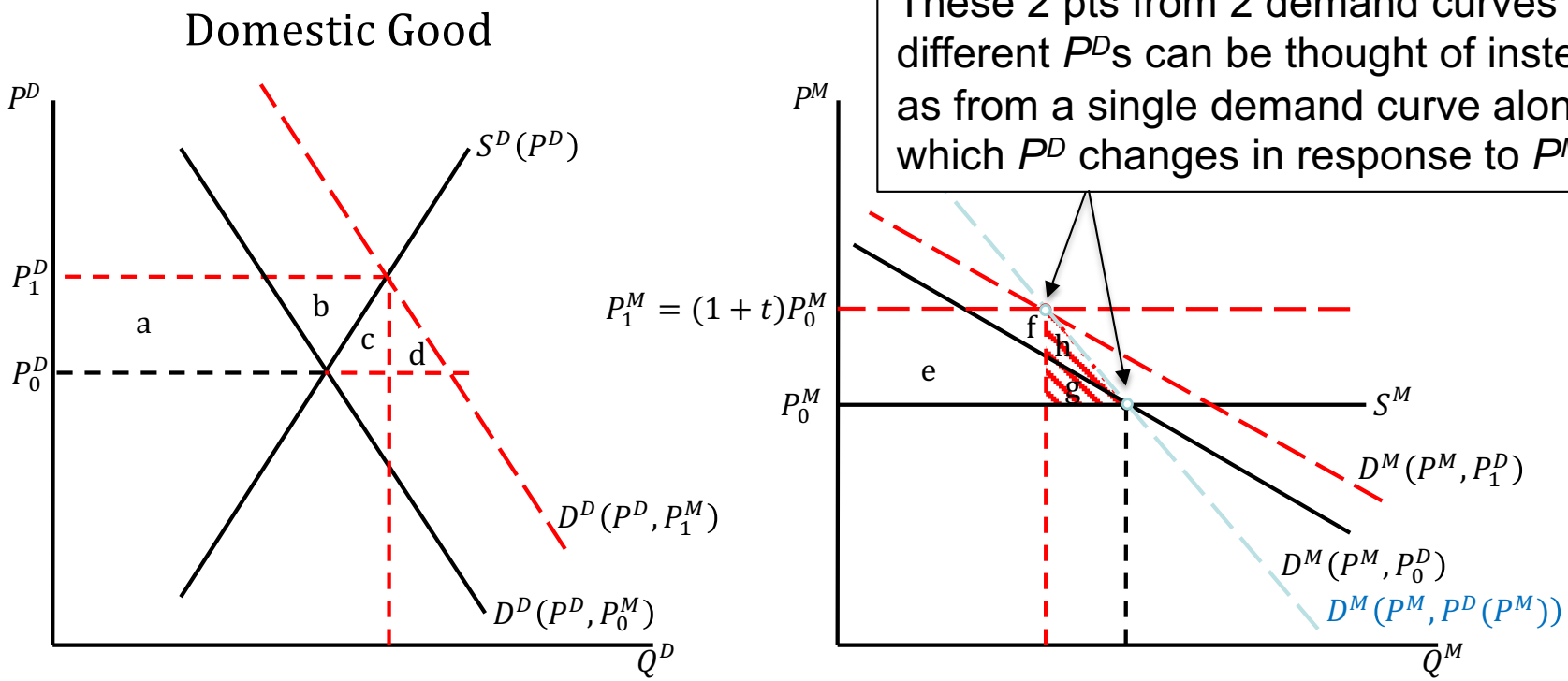

These 2 pts from 2 demand curves for different $P^D$s can be thought of instead as from a single demand curve along which $P^D$ changes in response to $P^M$.

$D^M(P^M, P_0^D)$
Is "*ceteris paribus*" demand curve

$D^M(P^M, P^D(P^M))$
Is "*mutatis mutandis*" demand curve

| Welfare Effects of Tariff: | |
|---|---|
| Dom sup's | +(a+b) |
| Dom dem's | −(a+b+c+d) |
| & | −(e+g) |
| Dom gov't | +(e+f) |
| Dom cty | −(c+d+g−f) |

But (c+d) = (f+h)
(Why? Trust me.)

So
Dom cty −(f+h+g−f)
= − (h+g)

Figure 4
Tariff on Imported Imperfect Substitute for Domestic Good

# Note on the Latin

- *Ceteris paribus* =
  - "other things being equal"
  - or here: "other prices being held constant"
- *Mutatis mutandis* =
  - "with things changed that should be changed"
  - or here: "other prices changing in response"

# Differentiated-Product Import, Small Country

- Bottom line:
  - You can correctly analyze a tariff on a differentiated import if you
    - Use just the market for it
    - With "*mutatis mutandis*" import demand curve
      - That is, one that does <u>not</u> hold the domestic price constant
      - But rather allows that price to change in response to the change in price of import
    - This will <u>not</u>, however, tell you what happens to
      - Price and quantities of the domestic good

# Differentiated-Product Import, Small Country

- What is needed to fully analyze a tariff on a differentiated product
  - "Cross elasticity of demand"
    - The elasticity of demand for the domestic good with respect to the price of the import:

$$\chi^{MD} = \frac{\Delta Q^D}{Q^{D0}} \Big/ \frac{\Delta p^M}{p^{M0}}$$

    - The elasticity of demand for the import with respect to the price of the domestic good:

$$\chi^{DM} = \frac{\Delta Q^M}{Q^{M0}} \Big/ \frac{\Delta p^D}{p^{D0}}$$

# Differentiated-Product Import, Small Country

- Cross elasticities
  - These will both be positive if the goods are substitutes
    - As they will be for differentiated products
    - Larger cross elasticity means closer substitutes
  - They would both be negative if the goods were complements, such as different products that are typically used together (e.g., bread and butter, wine and cheese, cars and gasoline)
  - These are even harder to find out values for than (own) supply and demand elasticities

# Pause for Discussion

# Questions

- If a country does not produce a good that is identical to something that it imports, does it follow that there would be no interest in levying a tariff on those imports?
- How would the analysis in Figure 4 differ if the imported good were a complement to the domestic good rather than a substitute?

# Questions

- How does the effect of a tariff in a small country differ depending on whether the import is identical to the domestic good or it is differentiated?
- With an unchanged tariff in the two-country model with imperfect substitutes, what will happen to prices in the two countries if there is a right-ward shift of
  - Home supply
  - Home demand
  - Foreign demand

# Outline

- Large country tariff
- Differentiated-Product Import, Small Country
- Import of Input to Production of Final Good
- Tariff on Imports from One Country but Not Another

# Tariff on Input to Production of Traded Final Good

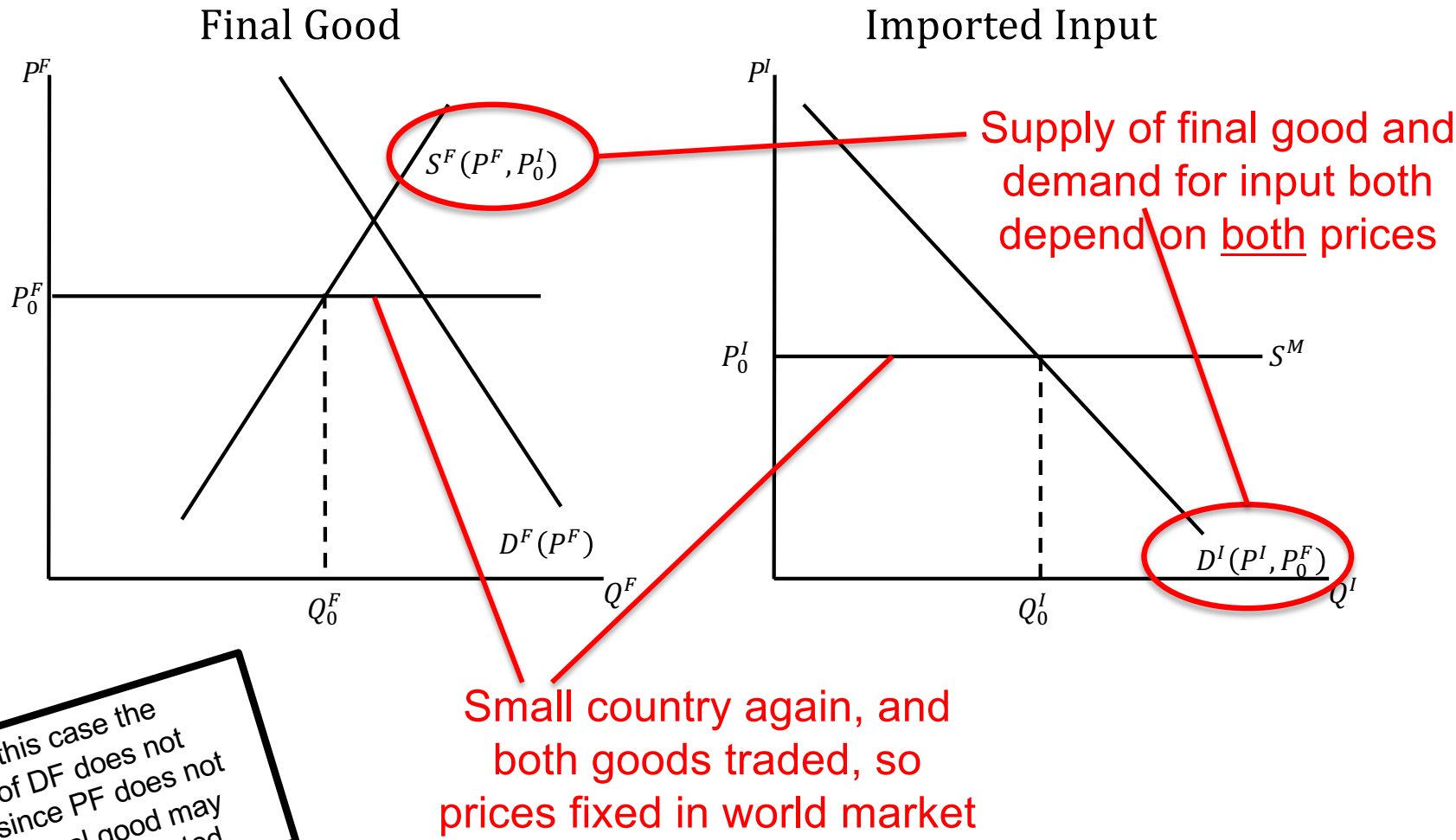


Note: In this case the position of DF does not matter, since PF does not change. Final good may be imported or exported.

Figure 5
Tariff on Imported Input to Traded Final Good Production

# Tariff on Input to Production of Traded Final Good

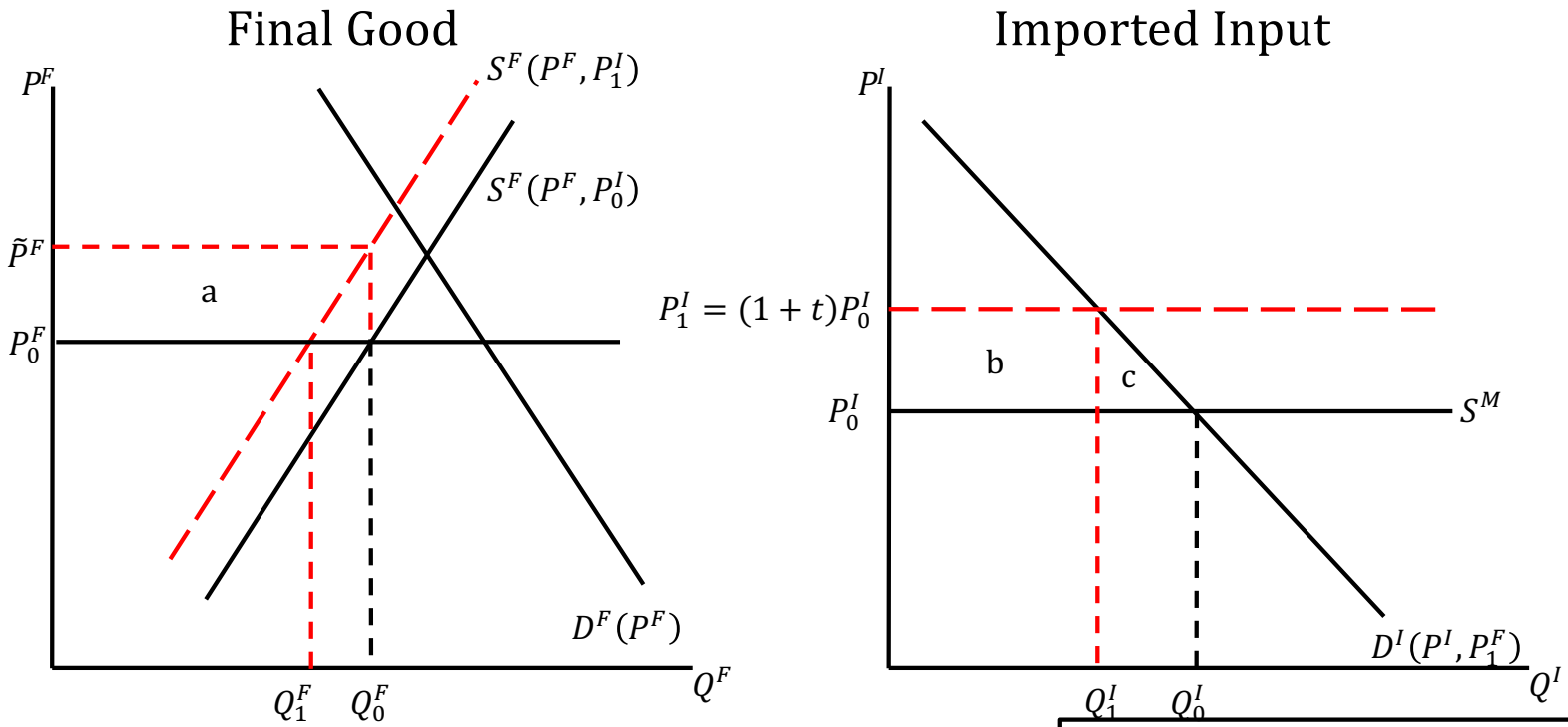


| Welfare Effects of Input Tariff | |
|---|---|
| • Dom sup's lose | –a = –(b+c) |
| • Dom dem's unhurt | 0 |
| • Dom gov't | +b |
| • Dom cty | –c |

Why a?

- $S^F$ shifts up by cost increase.
- If $P^F$ had risen to $\tilde{P}^F$ then suppliers would have been unharmed.
- Their loss from price <u>not</u> rising is area a

Figure 5

Tariff on Imported Input to Traded Final Good Production

# Tariff on Input to Production of Non-Traded Final Good

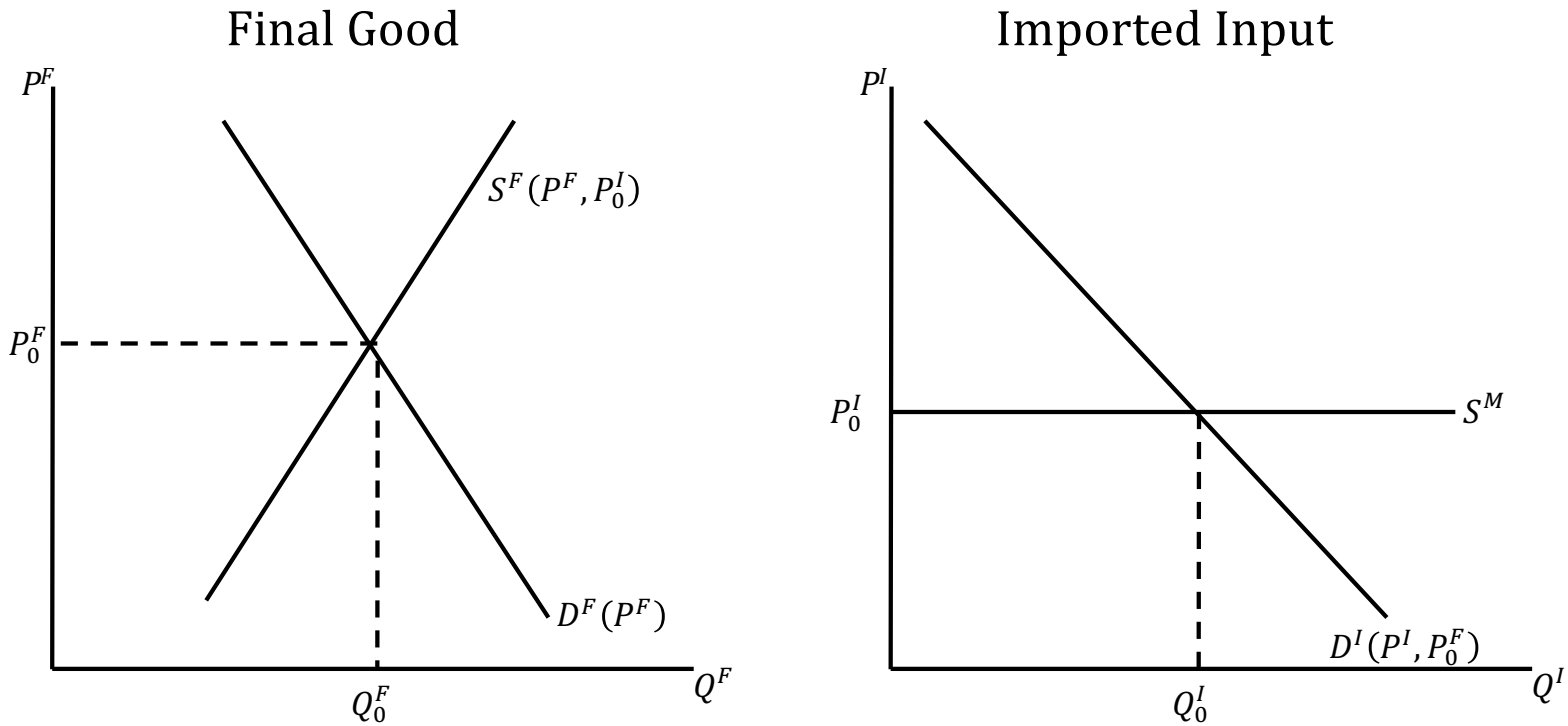


Figure 5
Tariff on Imported Input to Production of Non-traded Final Good

# Tariff on Input to Production of Non-Traded Final Good

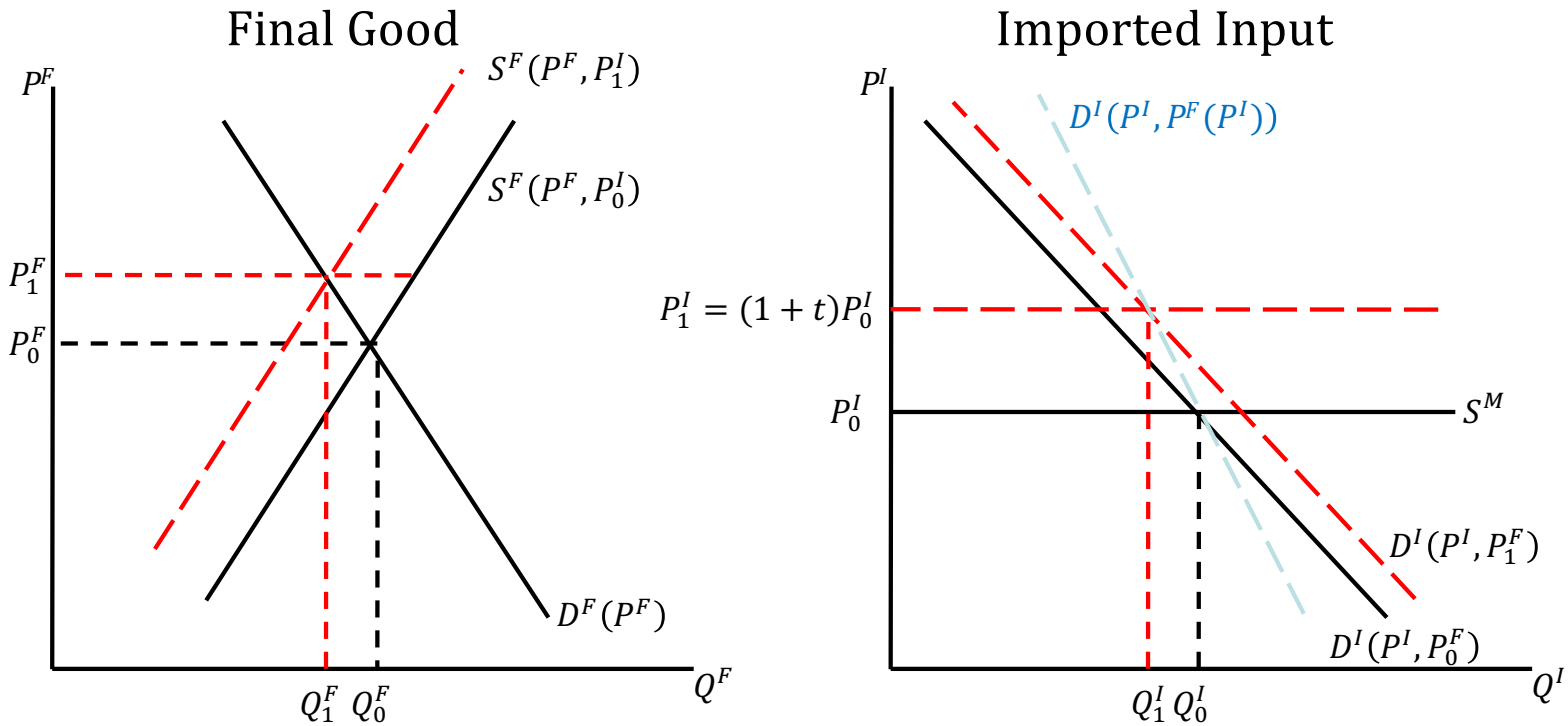


Figure 5
Tariff on Imported Input to Production of Non-traded Final Good

# Tariff on Input to Production of Non-Traded Final Good

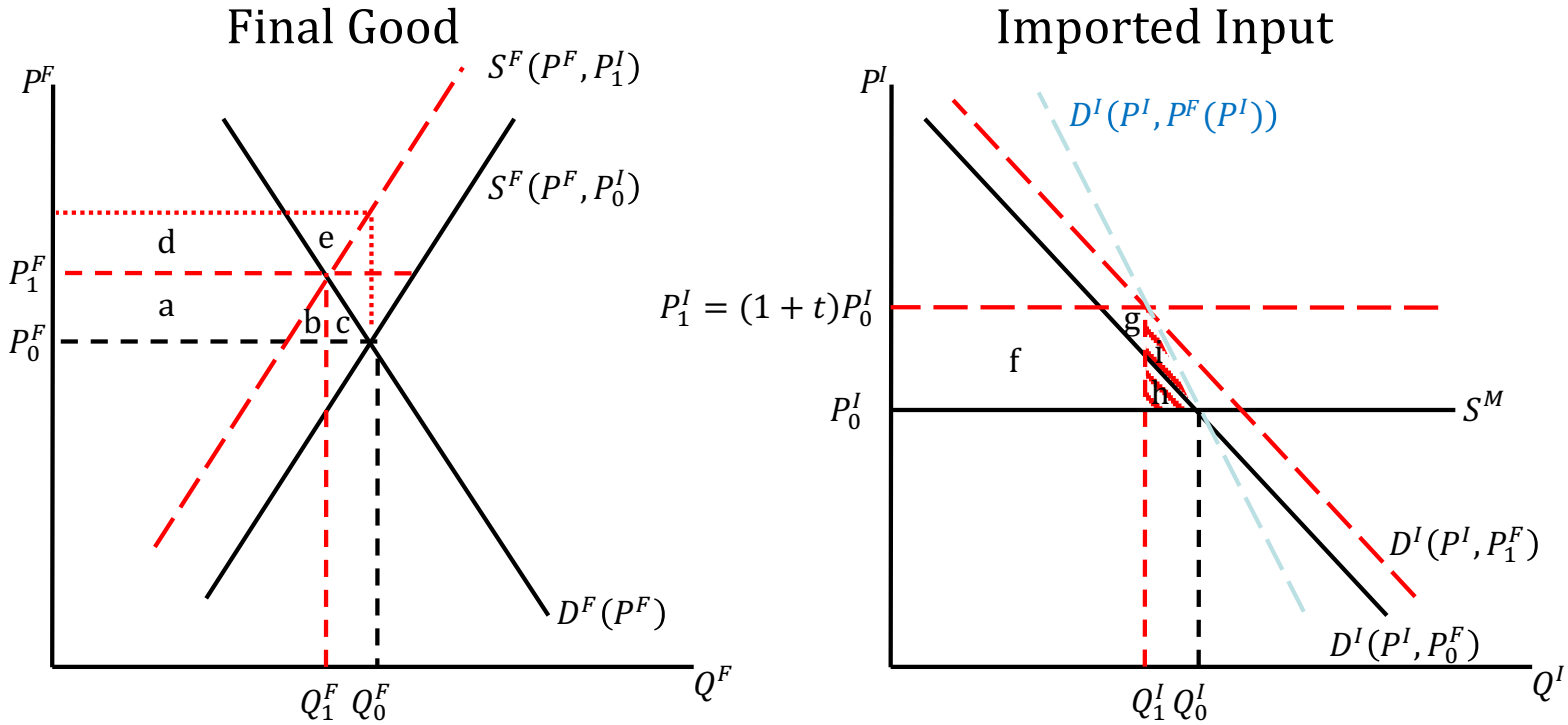


Welfare Effects of Input Tariff:

| | |
|---|---|
| Dom sup's | −(d+e) |
| Dom dem's | −(a+b+c) |
| Dom gov't | +(f+g) |
| Dom cty | −(a+b+c+d+e)+(f+g) |

But (a+d+e) = (f+h)
= what suppliers would have lost if $P^F$ had not risen

So Dom cty −(a+b+c+d+e)+(f+g)
=−(b+c) −(f+h) + (f+g)
= −(b+c+h)+g

And (b+c) = (g+ i)
The extra net loss to the private sector due to price rise from $P_0^F$ to $P_1^F$

So Dom cty − (i+h)

Figure 5
Tariff on Imported Input to Production of Non-traded Final Good

# Tariff on Input to Production of Traded or Non-Traded Final Good

- In either case, if we don't need to see the separate effects on domestic suppliers and demanders…
- The net welfare effect of the tariff can be found from just the import demand curve.
- BUT:
  - If the final good's price will rise with its increase in cost (thus other than the small country traded final good), the import demand curve should be the *mutatis mutandis* one that takes account of that final good price increase.

# Pause for Discussion

# Questions

- What, if anything, does this analysis tell you about the effects of Trump's tariffs on steel and aluminum? Aside from producers of the metals themselves, who is hurt and who is helped?

# Outline

- Large country tariff
- Differentiated-Product Import, Small Country
- Import Input to Production of Final Good
- Tariff on Imports from One Country but Not Another

# Tariff on One Country but Not Another
# with foreign countries exporting imperfect substitutes

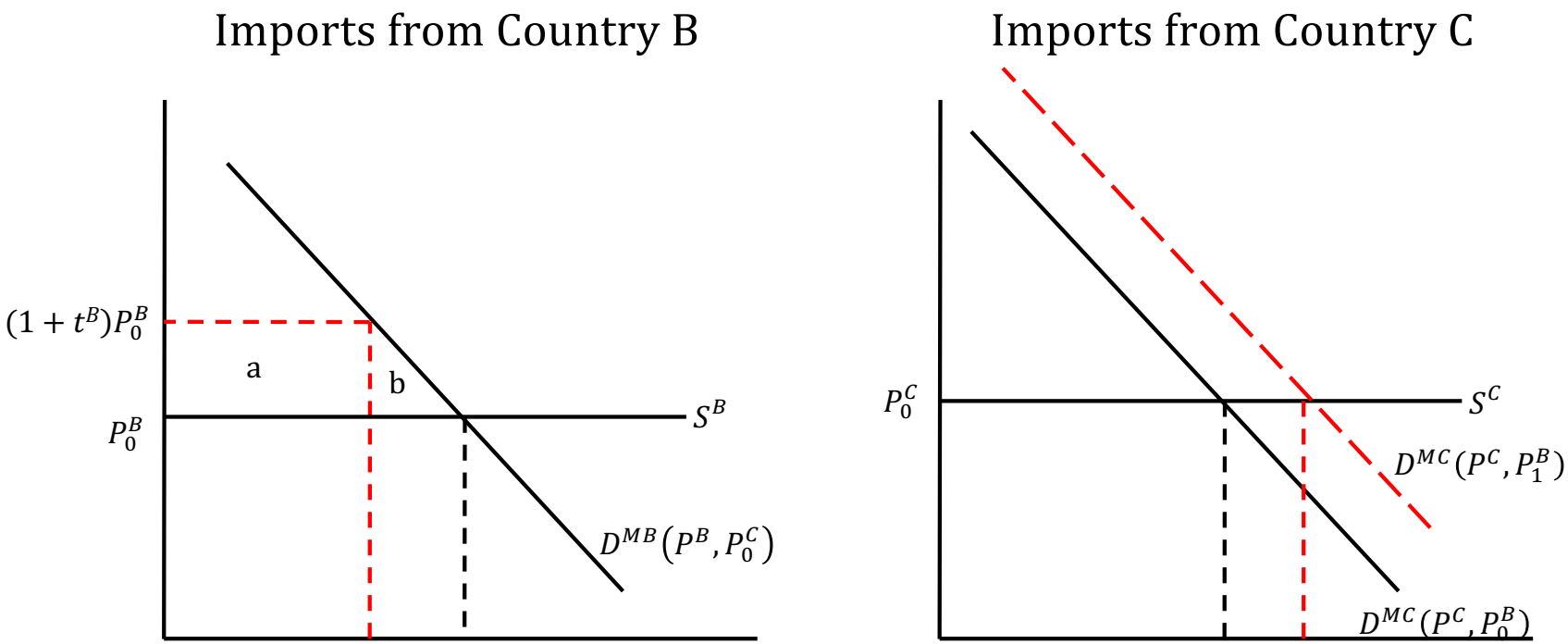


| Welfare Effects of Tariff on B: | |
|---|---|
| Dom pvt | −(a+b) |
| Dom gov't | +a |
| Dom cty | −b |

Figure 6
Tariff on imports from only Country B,
imperfect substitute for imports from Country C

# Pause for Discussion

# Questions

- Trump levied large tariffs on exports from China.
  - Based on this analysis, what would you expect the effects of those tariffs to be
    - On the exports of China?
    - On the exports of other countries?
  - How would it be different if foreign export supply curves were upward sloping?
  - How would it be different if imports from other countries were perfect substitutes?